Nombre:

Matemática

TANTOS COMO

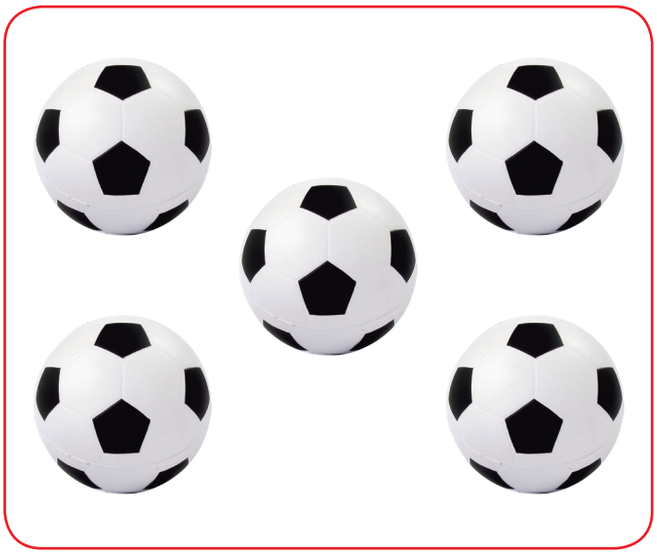

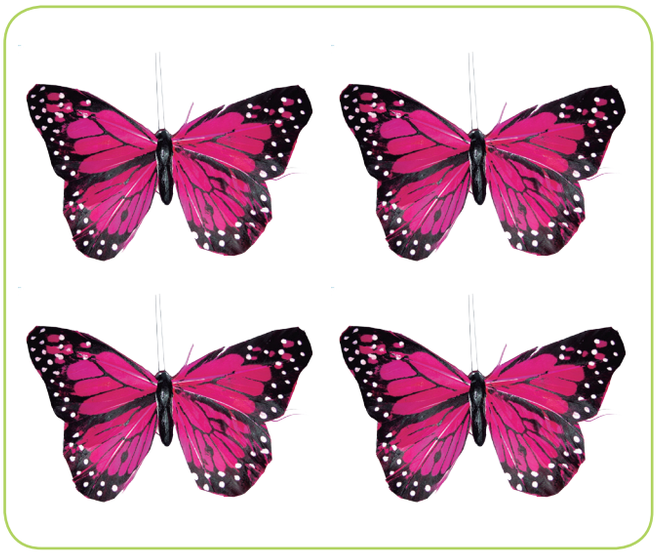

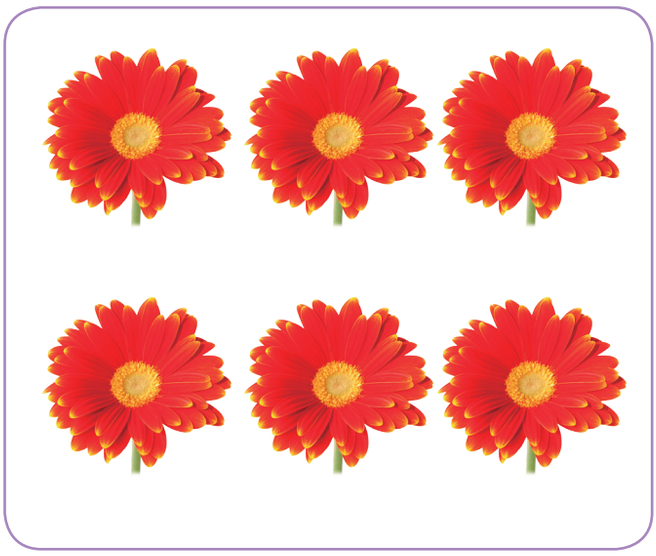

- *Dibuja tantos elementos como indica la agrupación del costado.*